Making one dollar

Date:

There are 100 cents in $1.

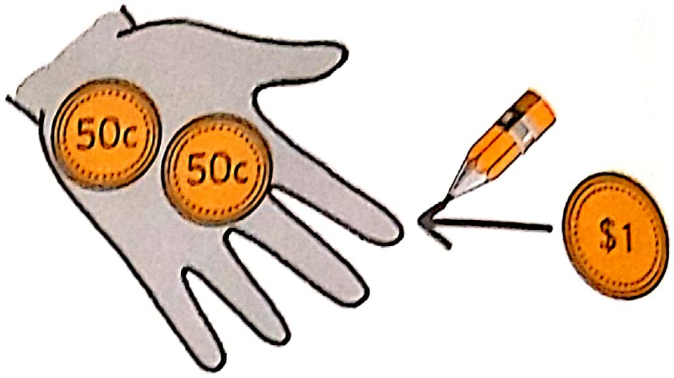

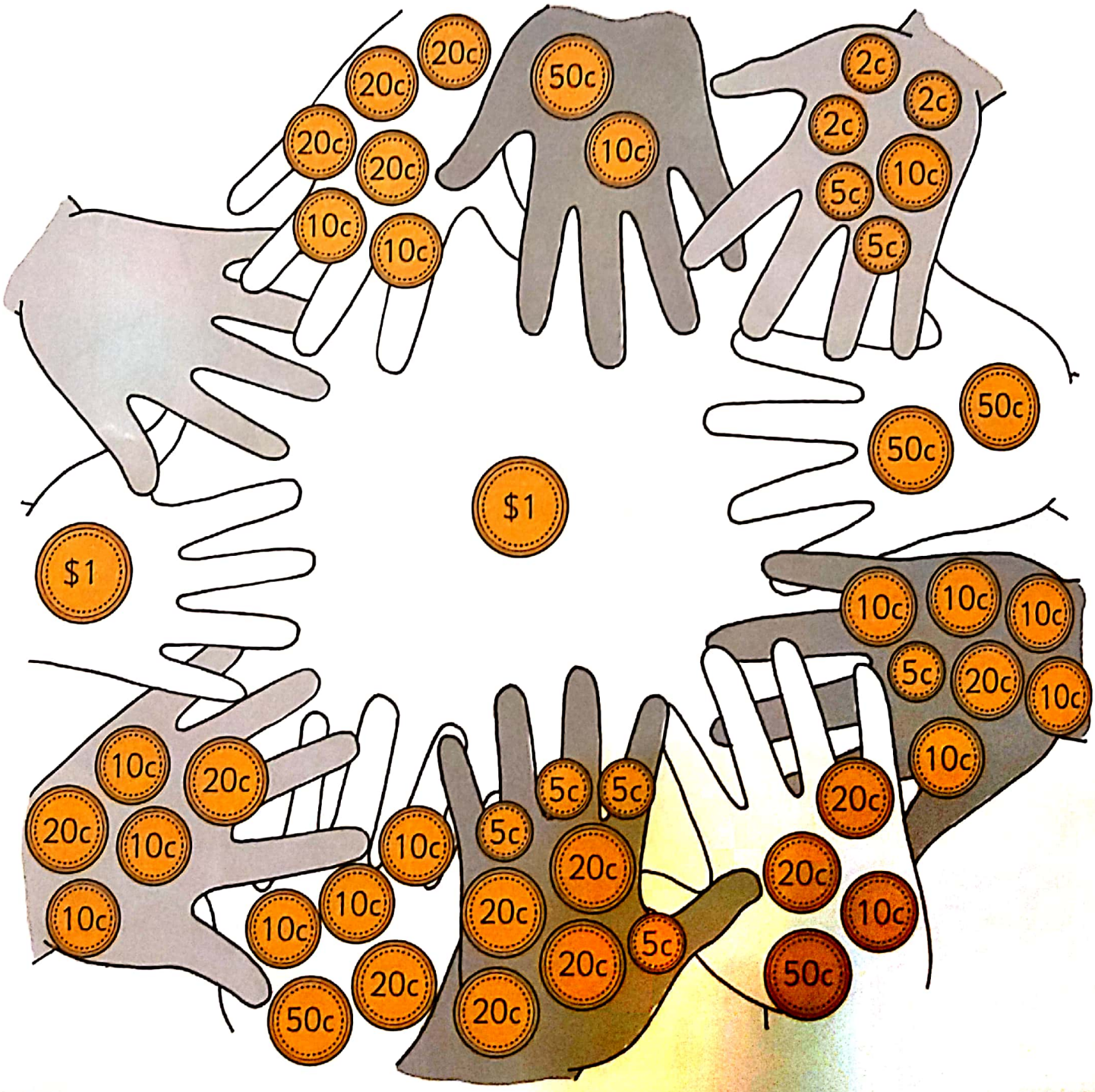

Draw arrows to show which sets of coins are worth $1.

Scanned with CamScanner

Shopping problems

Date:

SALE $20 off any item over $50

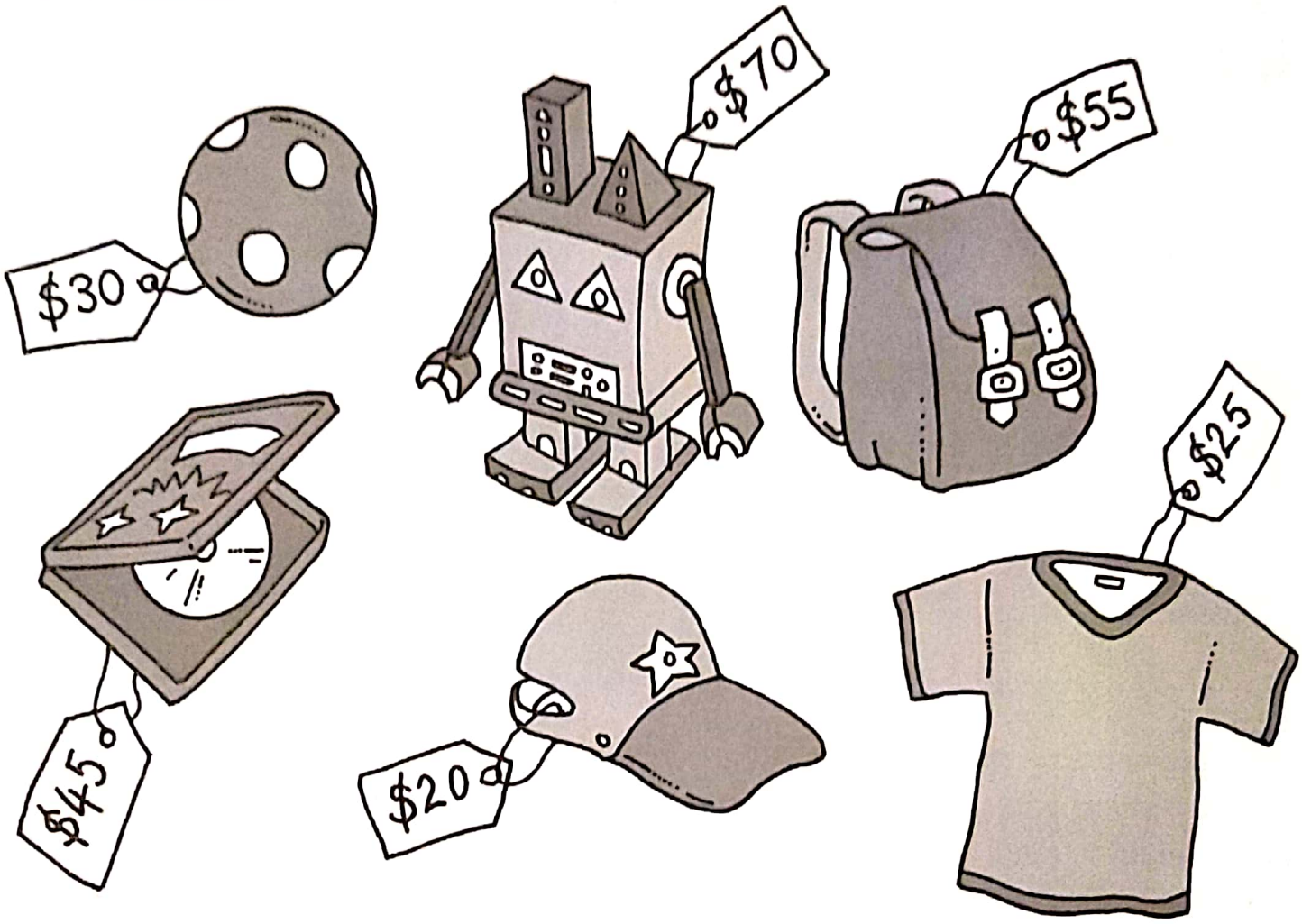

1 How much will these cost?

a the cap

_____

b the ball

_____

c the t-shirt and the robot

_____

d the bag and the ball

_____

e the DVD and the t-shirt

_____

f the robot and the bag

_____

Scanned with CamScanner

How much change will you get?

Date:

1 Draw coins to show your change from 20 cents.

I buy	My change from 20 cents is
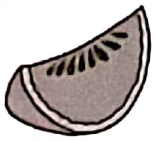 15 cents	
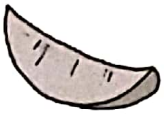 12 cents	
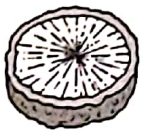 17 cents	
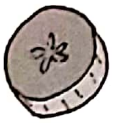 9 cents	
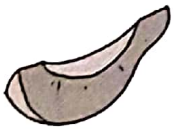 13 cents	

2 Work out how much change you would get.

Money given	Total to pay	Change
$10.00	$1.00	
$10.00	$7.00	
$10.00	$5.00	
$20.00	$12.00	
$20.00	$4.00	
$100.00	$60.00	

Scanned with CamScanner